From Darwin to the Moon, the experience of using a virtual microscope for teaching and outreach

- Simon Kelley, Andy Tindle (Earth and Environmental Sciences Dept),
- and Peter Whalley (Knowledge Media Institute).
- The Open University

Open University petrological microscopes through the years

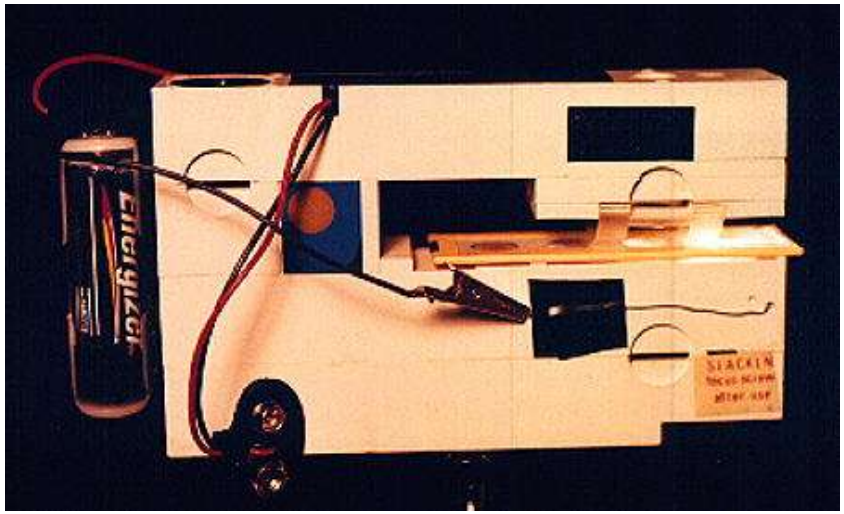

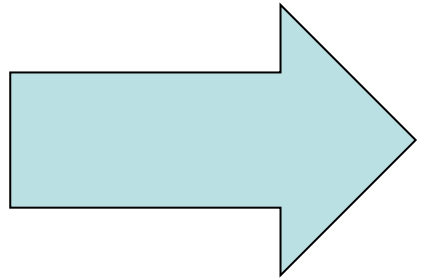

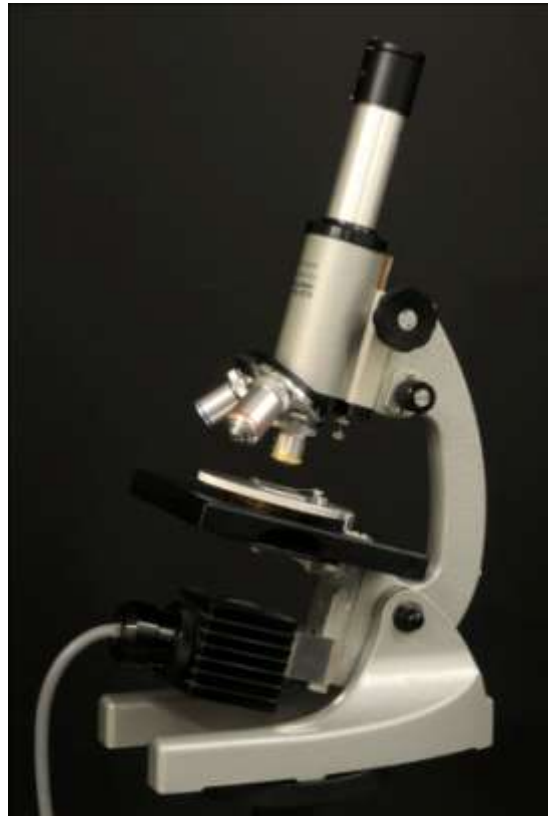

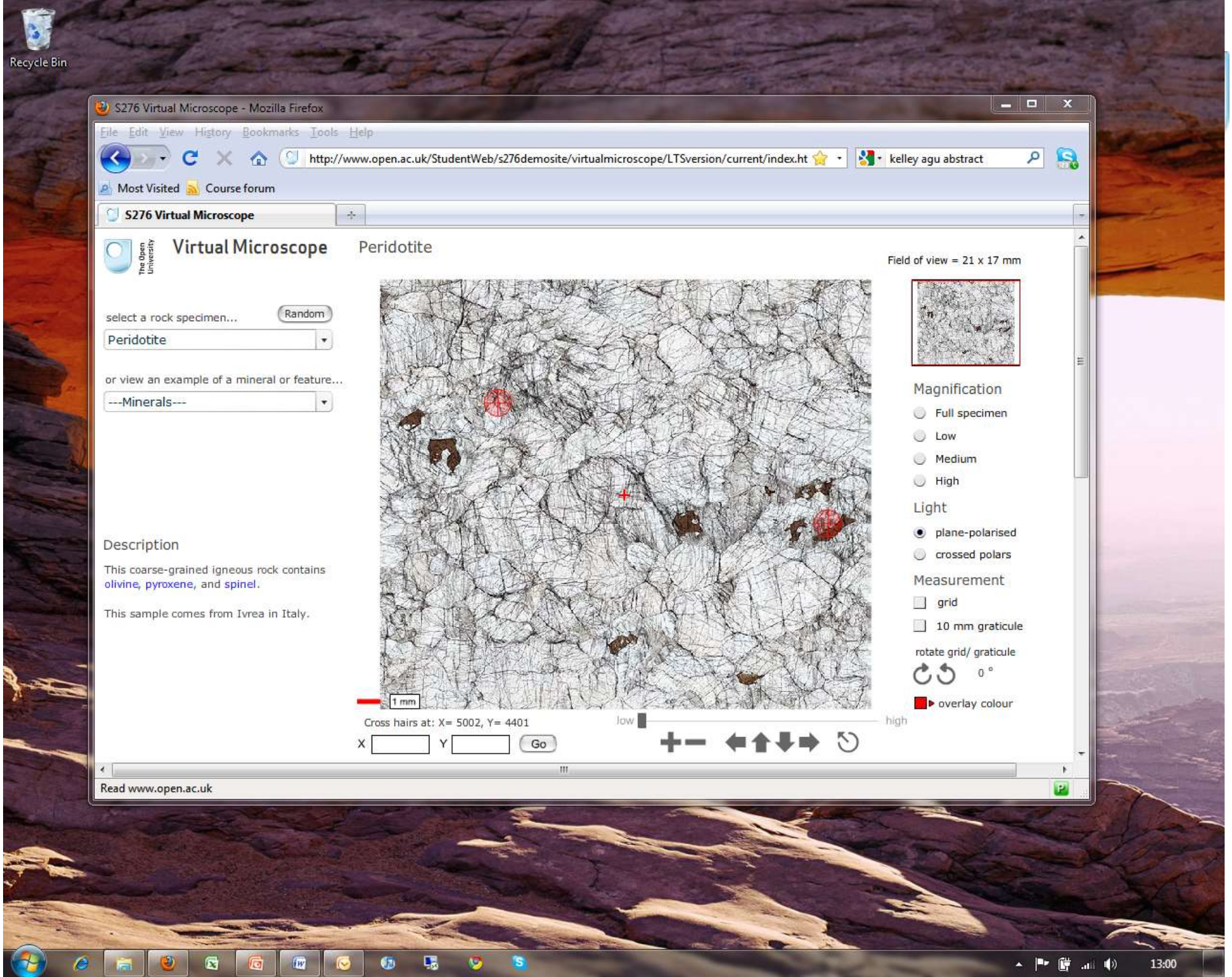
Recycle Bin
S276 Virtual Microscope - Mozilla Firefox
File Edit View History Bookmarks Tools Help
http://www.open.ac.uk/StudentWeb/s276demosite/virtualmicroscope/LTSversion/current/index.ht
kelley agu abstract
Most Visited
Course forum
S276 Virtual Microscope
Virtual Microscope
Peridotite
Field of view = 21 x 17 mm
select a rock specimen...
Random
Peridotite
or view an example of a mineral or feature...
---Minerals---
Magnification
Full specimen
Low
Medium
High
Light
plane-polarised
crossed polars
Measurement
grid
10 mm graticule
rotate grid/ graticule
0 °
overlay colour
Description
This coarse-grained igneous rock contains olivine, pyroxene, and spinel.
This sample comes from Ivrea in Italy.
1 mm
Cross hairs at: X= 5002, Y= 4401
low
high
X
Y
Go
Read www.open.ac.uk
13:00

The Virtual Microscope

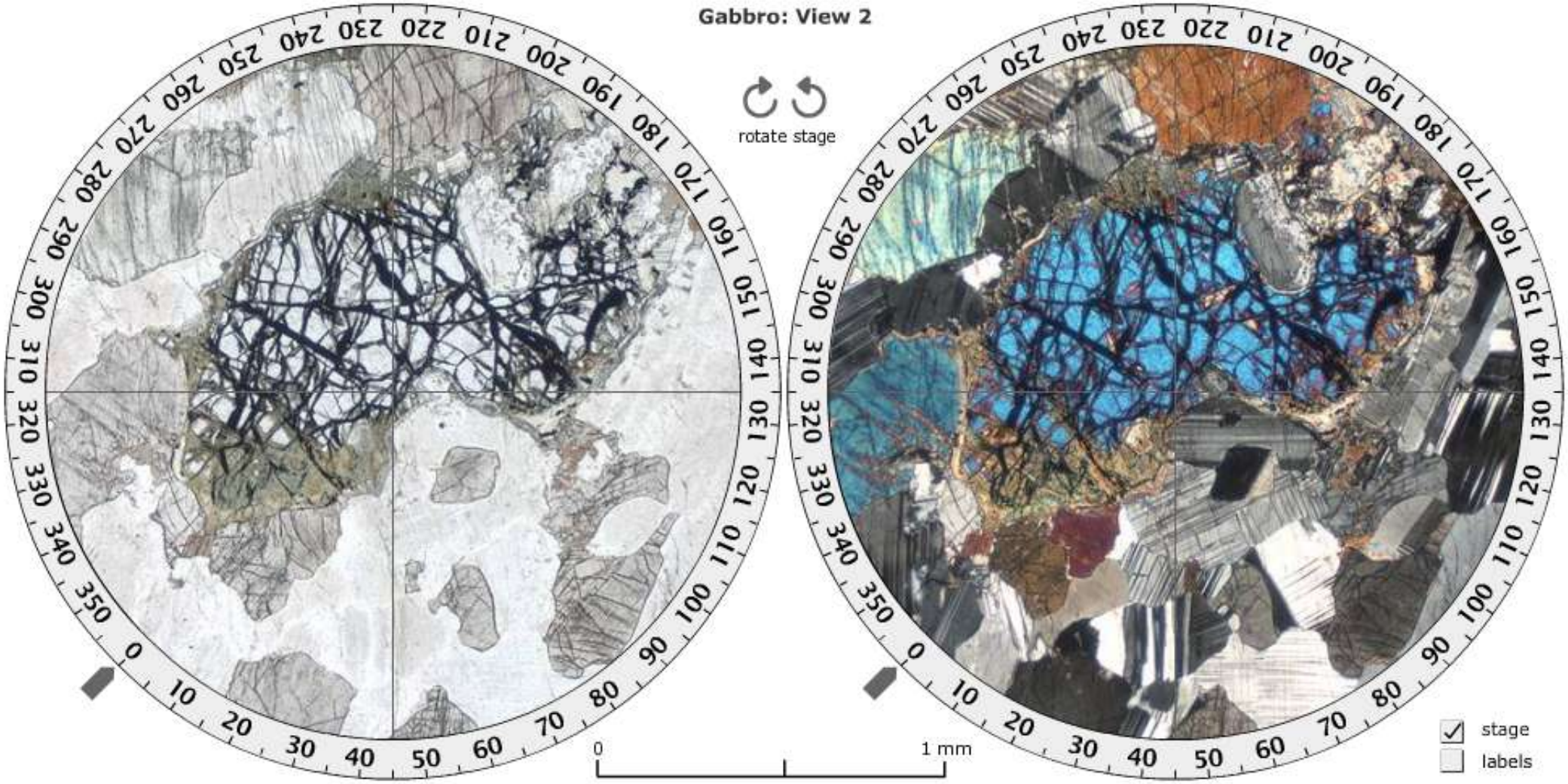

return to top

preload files

Teaching

- Why we developed a virtual microscope
- From passive to active learning
- Gaining practical skills

Teaching petrology – books and images

Chapter 3 Minerals and the microscope

Although modern Earth Sciences departments use expensive and sophisticated electronic equipment to study minerals and rocks, the polarising microscope (which was the height of instrumental sophistication in the later 19th and early 20th centuries) remains an important tool in **petrology** (the study of rocks). This chapter gives an overview of crystal optics, a basic understanding of which is essential for use of the polarising microscope in **petrography** (the description of rocks). By identifying minerals and examining their interrelationships, petrographic evidence can be used to identify rocks and deduce how they formed.

3.1 The nature of light

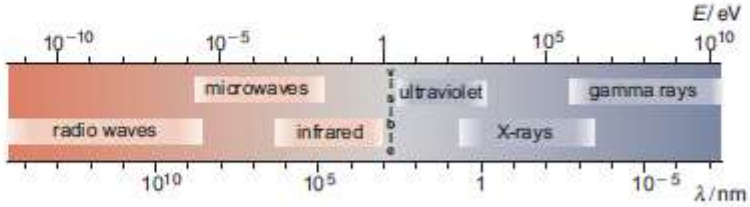

Light is a form of **electromagnetic radiation**, but it is only a small part (the visible part) of the whole electromagnetic spectrum, which also includes X-rays, ultraviolet and infrared radiation, and microwaves (Figure 3.1). The wavelengths of visible light span the region of the electromagnetic spectrum from about 400 nm (violet) to about 700 nm (red). Some of the properties of waves, with which you may already be familiar, are summarised in Box 3.1.

Figure 3.1 The electromagnetic spectrum. Note that wavelength, λ, *decreases* from left to right, but wave energy, E, *increases* in the same direction.

But what about practical skills…

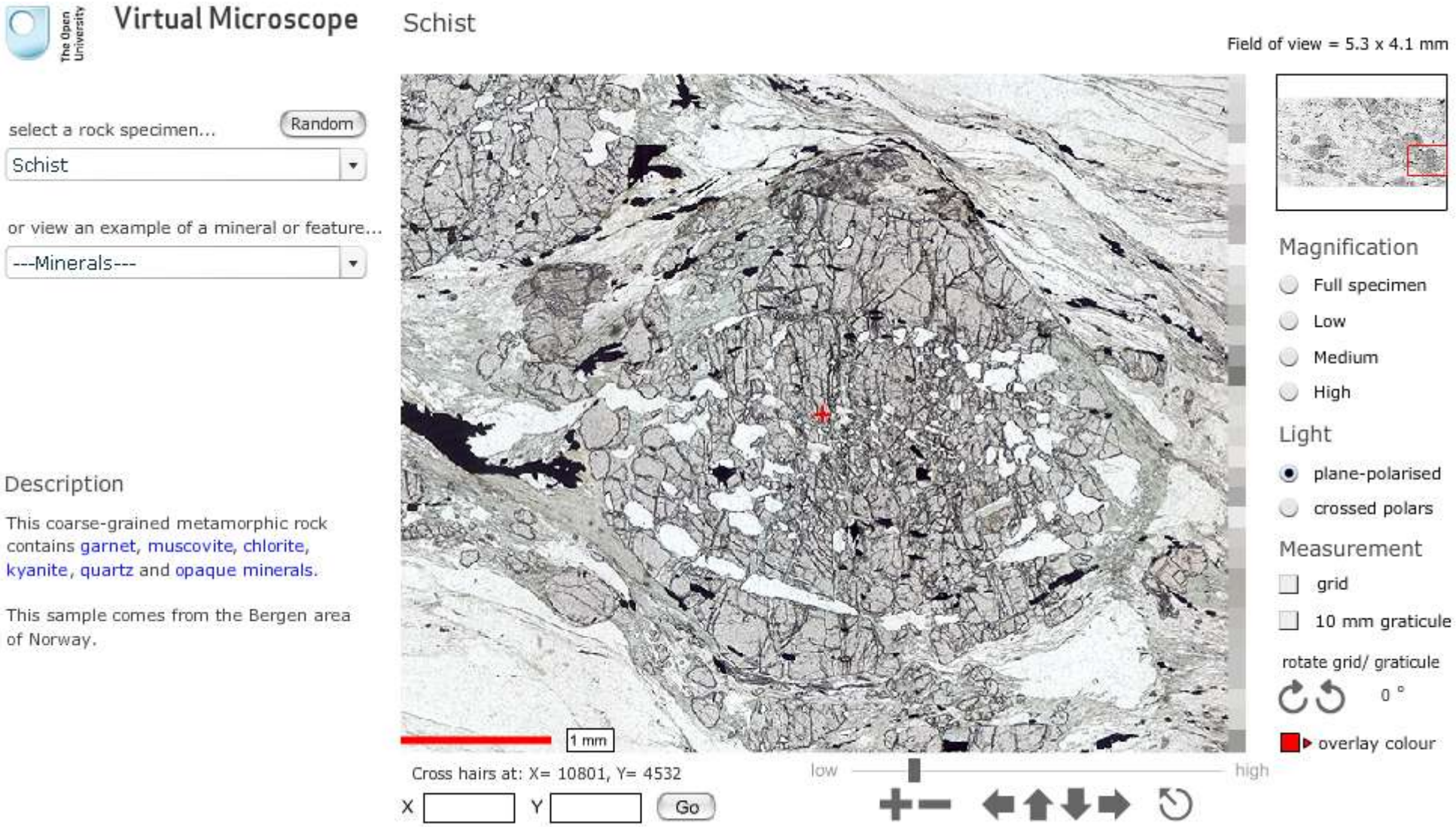

We had one hour to introduce new students to practical petrology microscopy

Activity 3.4 Introduction to the Virtual Microscope

You should allow about 1 hour for this activity, which introduces the Virtual Microscope.

During this course, you will be using the Virtual Microscope (VM), a system for viewing and exploring microscope slides (thin sections) of rocks using a computer and an internet browser window. The VM reproduces, and in some cases extends, the capabilities of the real microscope.

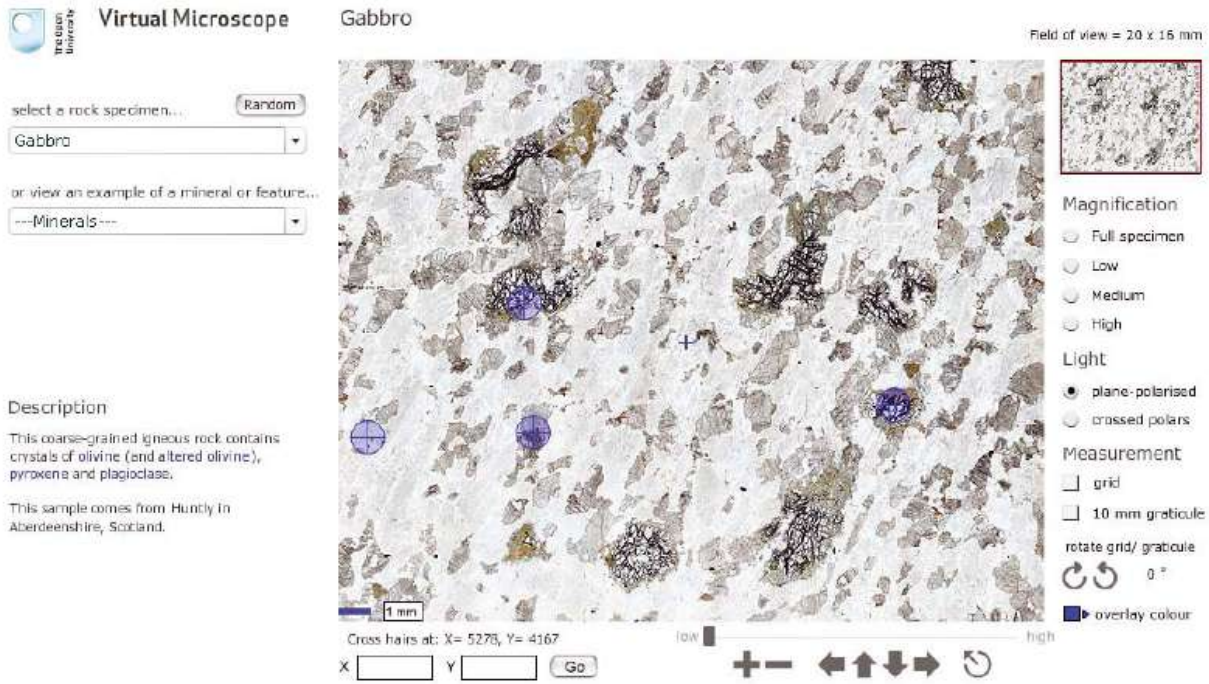

Figure 3.4.1 A view of the main screen of the Gabbro page in the Virtual Microscope.

Open the VM on DVD 1 or on the course website and you should see a screen similar to the one shown in Figures 3.4.1 and 3.4.2. We will use the gabbro thin section to illustrate the Virtual Microscope, but this may not be the image that appears the first time you access the VM.

And then they were studying rock thin sections

Activity 3.5 Exploring mineral properties in thin section

You should allow about 20 minutes for this activity.

For this activity you will require the Virtual Microscope. Use the drop-down menu of rock names to navigate to the thin sections specified.

Question 3.5.1

Look at the thin section of quartzite in plane-polarised light. It contains many different grains of the same mineral (quartz). Can you see any boundaries between grains? Why are they not very clear? Now select crossed polars. Can you distinguish between different grains more easily? If so, what is the explanation for this?

Question 3.5.2

Examine the thin section of peridotite, first in plane-polarised light, then between crossed polars. It contains abundant grains of the mineral olivine. How do (a) relief and (b) interference colours of olivine compare with those seen in the quartzite?

Question 3.5.3

Look at the granite thin section in plane-polarised light. Note the brown mineral. Select one of the rotating view hot spots containing the mineral. What happens to the colour of this mineral when it is rotated in plane-polarised light? What is this phenomenon called? What is its origin?

Question 3.5.4

Look at the thin section of schist. Note the large, equidimensional (garnet) crystals in plane-polarised light. These crystals seem to stand out from the slide and have more surface texture than the surrounding minerals. They are said to have high relief. How does the relief of these crystals compare with the relief of the other crystals in the slide? Now look at the thin section between crossed polars. What happens to the garnet crystals when the stage is rotated? What term describes crystals that exhibit this property? From this optical behaviour, what is the crystal system of garnet?

Assessing students practical skills

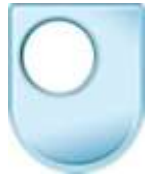

Seeing – Identifying - Classifying

Continuous assessment questions

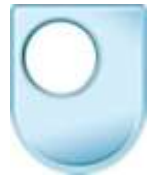

This rock specimen contains holes and when a thin section is made of such a rock the holes are visible as areas with no large crystals, but they are not completely blank. The holes appear colourless in plane-polarised light but black between crossed polars, often with fine dust which is the polishing material. Some holes contain bubbles in the glue (such as the one at location (3265, 3280), others show glue and darker areas of polishing material (such as the one at location 7566, 5580). You will see at least 10 holes in the thin section; these are important in your answers to this question.

- a. Describe rock specimen *Unknown* 7 in the Digital Kit using the ‘zoom’ and ‘pan’ features to examine the sample at a range of magnifications. You should note, in particular, colour, grain size, texture and any other features. Do not attempt to name any individual mineral at this stage.

More questions – using locations

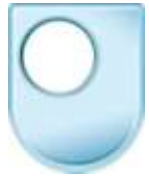

1. Identify the mineral at the centre of hotspot location ‘View 1’, giving your reasons
2. Identify the mineral at location (9352, 2983), giving your reasons.
3. The mineral at location (9210, 2728) is normally colourless but all the examples in this rock are altered and thus appear deep brown in colour. Nevertheless, the mineral preserves its original characteristics other than colour. Identify the original mineral, giving your reasons.

The virtual microscope online

http://microscope.open.ac.uk

Student experience

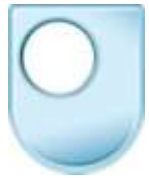

- Students and tutors engaged with the new virtual microscope with enthusiasm
- Staff reported that students at residential school were at least as well prepared having studied petrology using the virtual microscope
- Some staff and students miss the physical interaction and ‘real rocks’ of the kits

Outreach

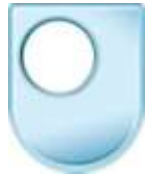

- Joint project with the Sedgwick Museum, Cambridge
- The STFC and OU-NASA virtual microscopes

Darwin Year

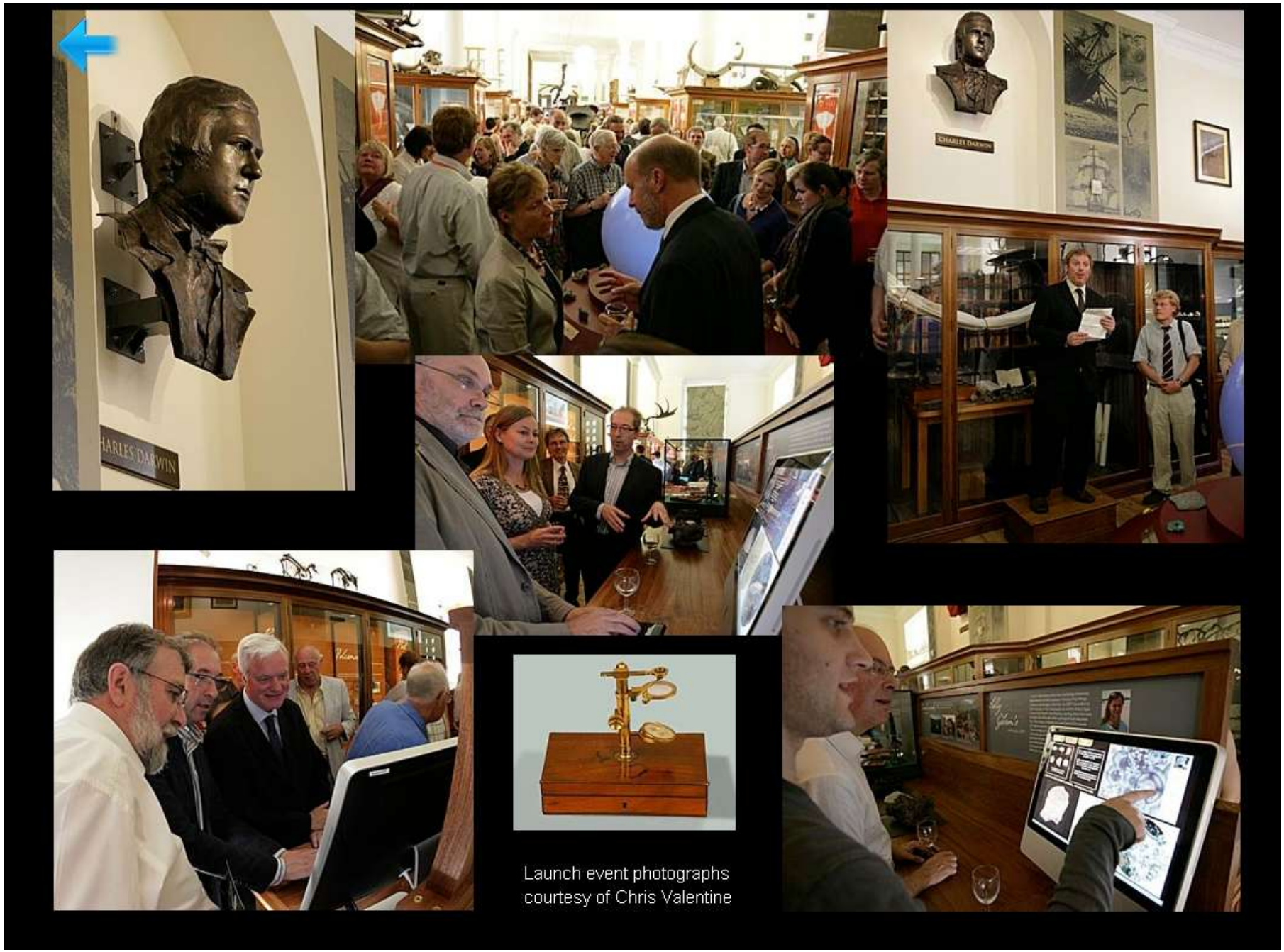

Launch event photographs
courtesy of Chris Valentine

Darwin the geologist

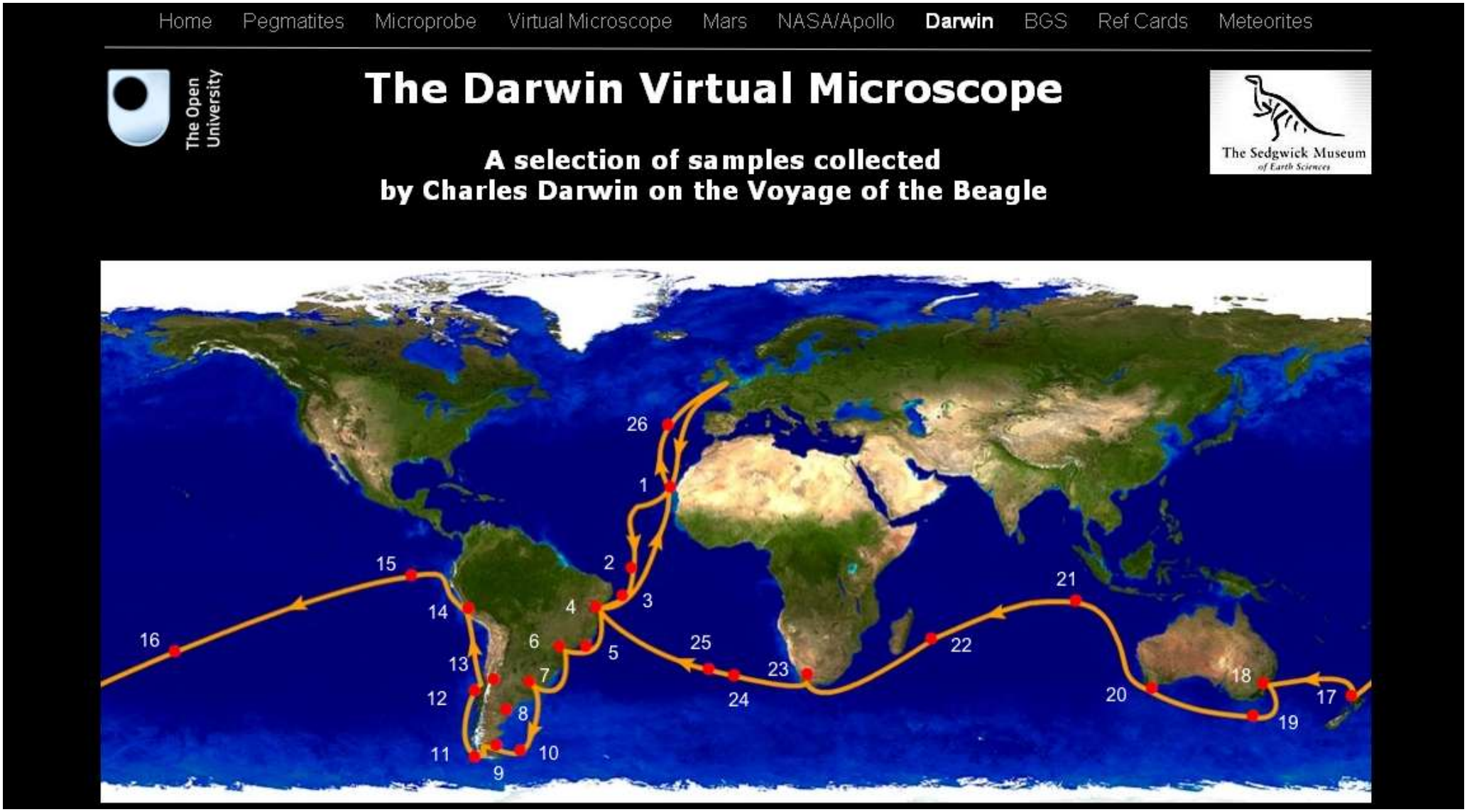

The Darwin VM

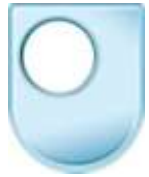

- The Darwin virtual microscope can be viewed at:

  microscope.open.ac.uk

Saint Helena

The Open University

The Sedgwick Museum of Earth Sciences

CD3717 Consolidated beach sand

CD3717 Consolidated beach sand

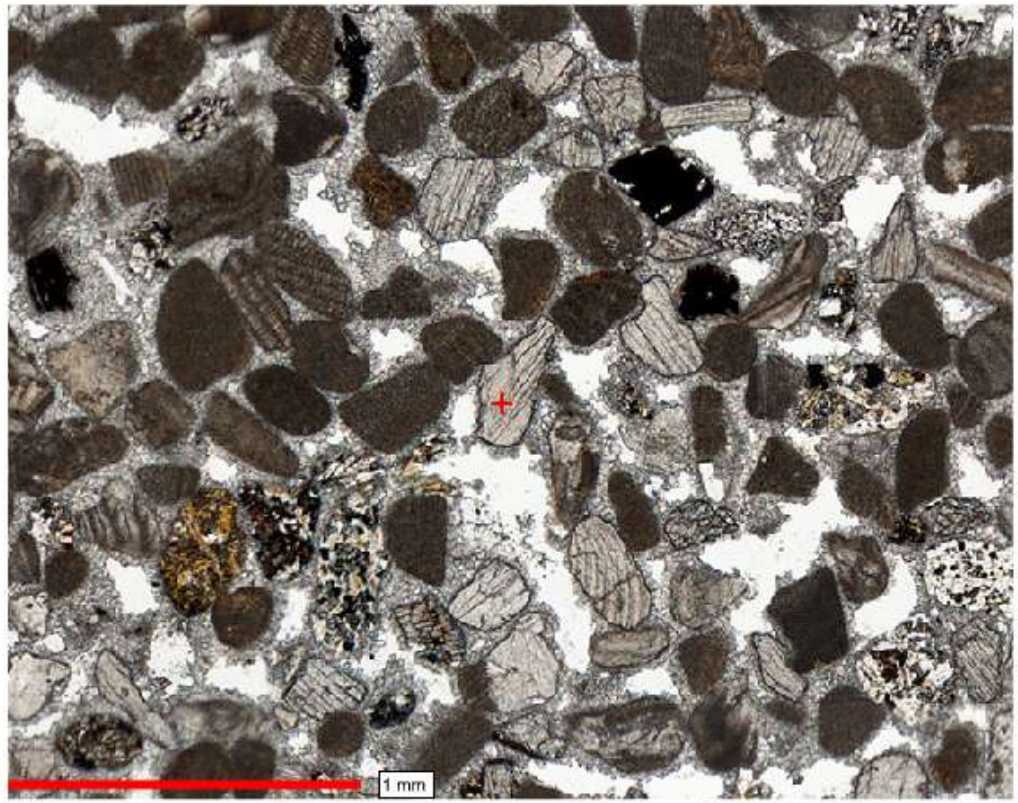

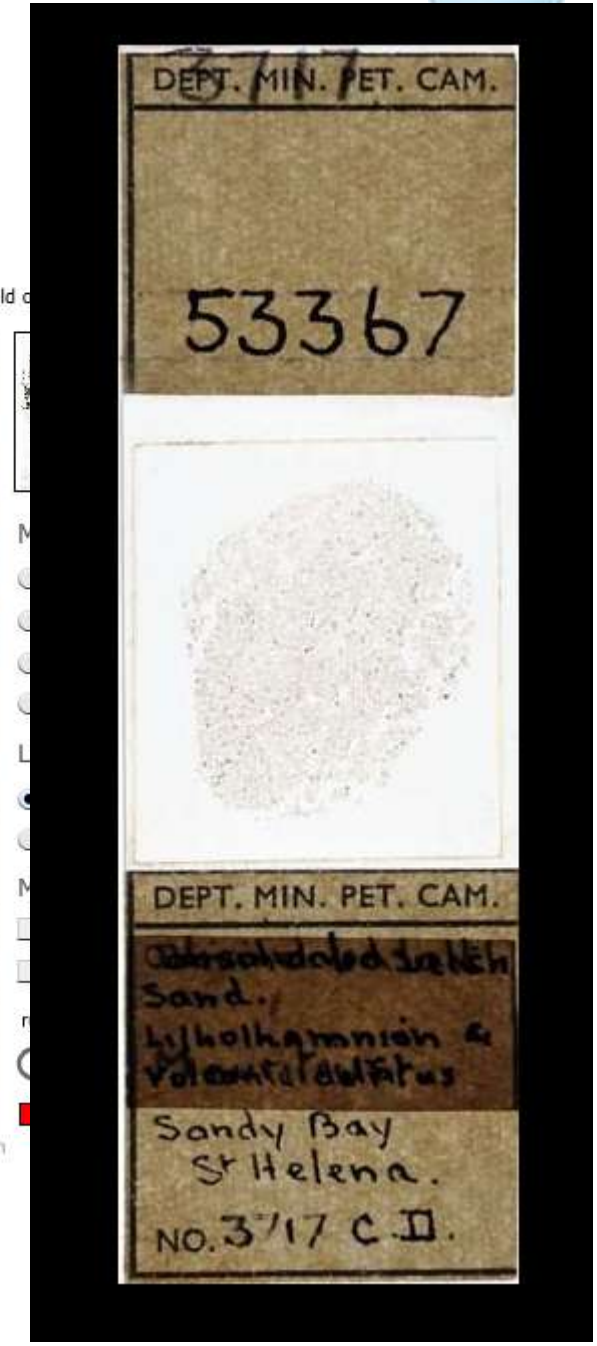

Cross hairs at: X= 5538, Y= 4506

low high

X Y Go

Field c

Description

A complex consolidated beach sand consisting of both igneous and sedimentary material. Individual mineral grains such as pyroxene occur with igneous rock fragments, ovoid micritic pellets and shell fragments are all cemented together with a spary calcite cement.

Location: Saint Helena

Access to rare samples such as moon rocks

The Lunar virtual microscope can be viewed at:
microscope.open.ac.uk

Home Pegmatites Microprobe Virtual Microscope Mars **NASA/Apollo** Darwin BGS Ref Cards Meteorites

The Open University

OU-NASA Virtual Microscope

NASA

Welcome

The Open University's Department of Earth and Environmental Sciences and Knowledge Media Institute have been working on virtual microscopes for many years. This collaboration has resulted in the creation of virtual microscopes for teaching purposes (current microscopes form part of two courses - S276 *Geology* and S339 *Understanding the Continents*). More recently we have established partnerships with other organizations (such as the Sedgwick Museum in Cambridge) to create microscopes for a more general audience.

The application you see here is the outcome of a partnership with NASA Johnson Space Center (the home of Moon rock collected by the Apollo astronauts between 1969 and 1972), and in particular with NASA scientists Everett Gibson, Gary Lofgren and Charles Meyer. Colin Pillinger of the Open University's Planetary and Space

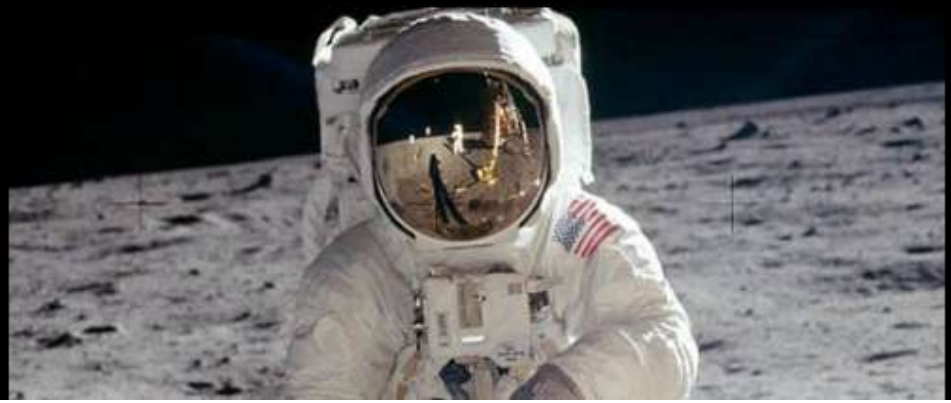

Lunar virtual microscope

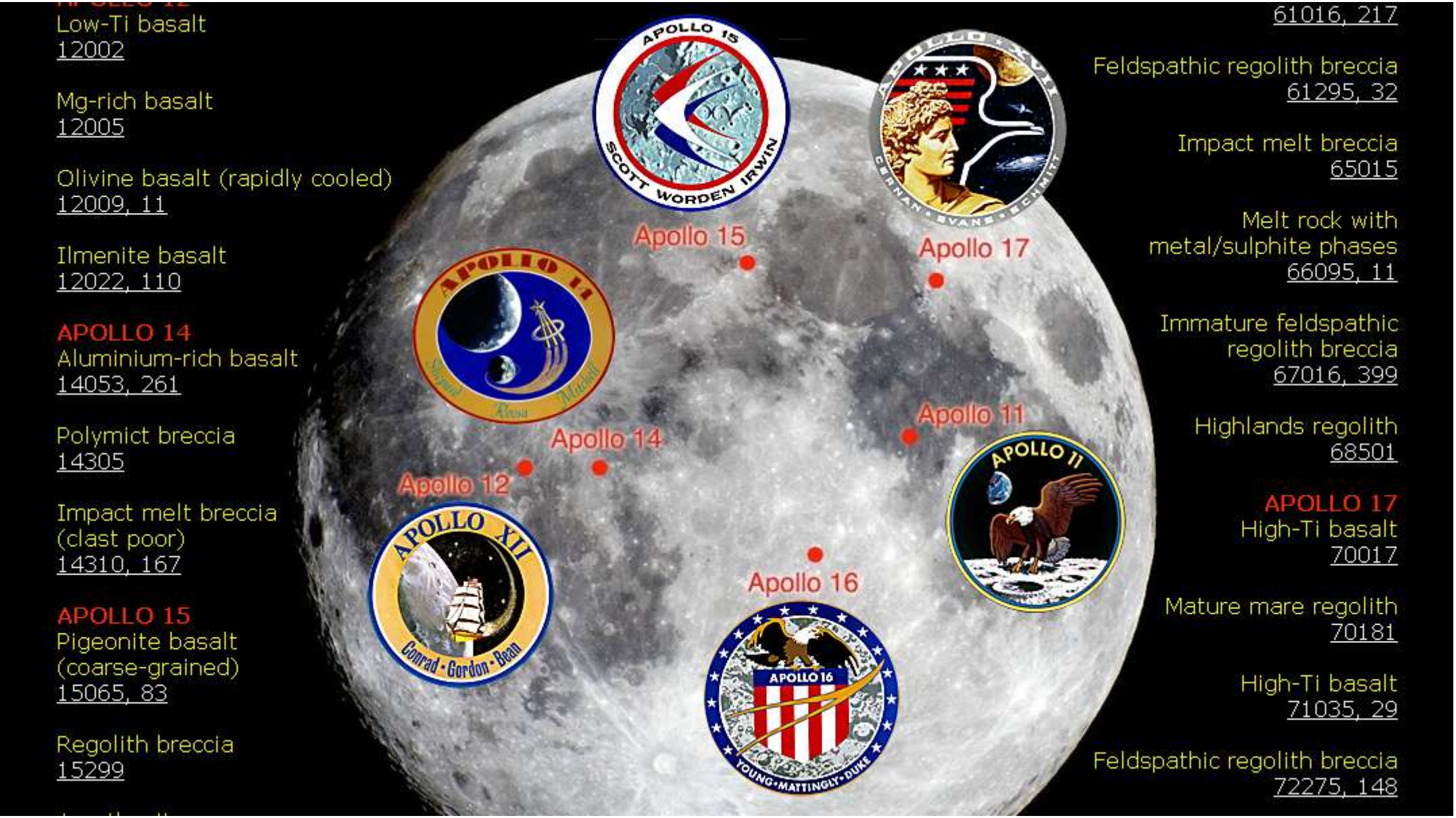

74220 Lunar soil

OU-NASA Virtual Microscope

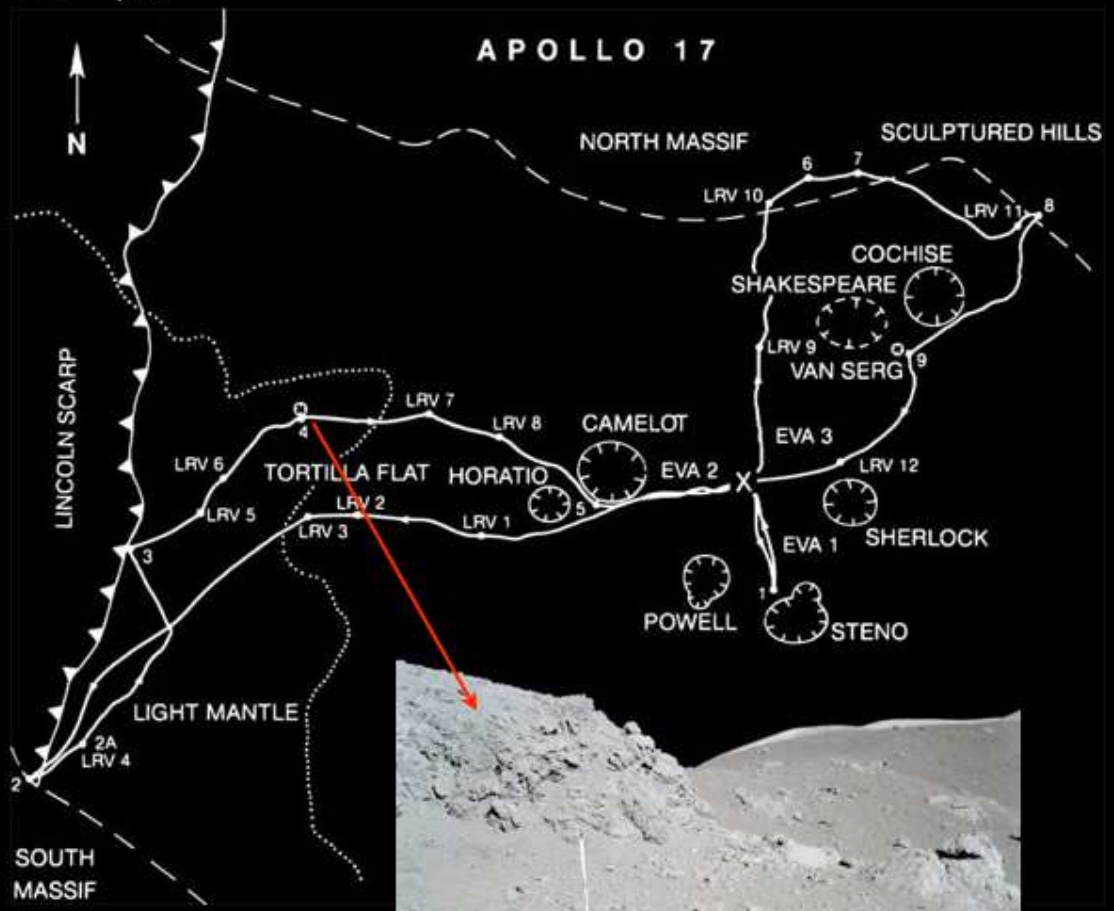

Click here for a QTVR panoramic movie of this location

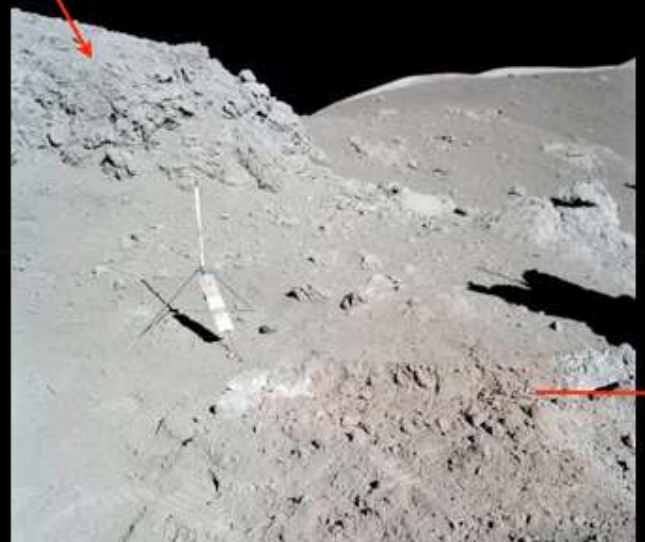

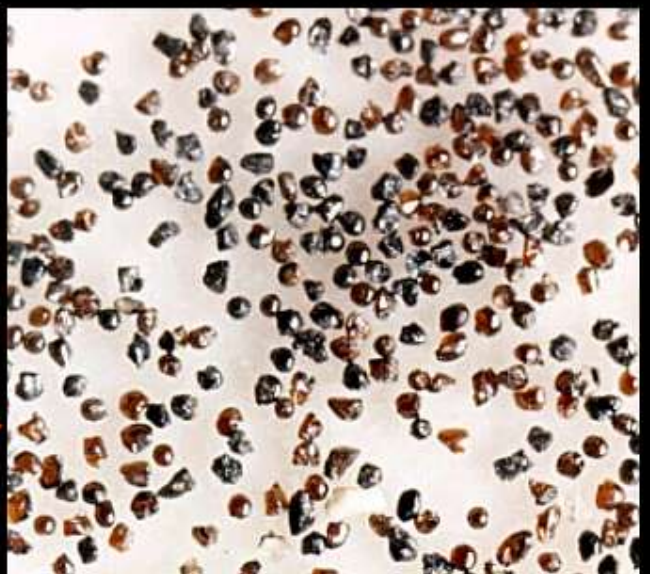

Apollo 17: Orange spherule regolith (sample # 74220)

Soil sample 74220 was discovered at Shorty Crater. Most of the sample consists of orange glass although a proportion of the glass has devitrified and is now black where fine olivine needles and ilmenite feathers have grown. Compositionally the black "glass" is identical to the orange glass.

The sample is part of a pyroclastic deposit and has the same age as the mare basalts (3.6 billion years old).

74220 Orange spherule regolith

Field of view = 2.2 x 1.7 mm

select a rock specimen...

74220 Orange spherule regolith

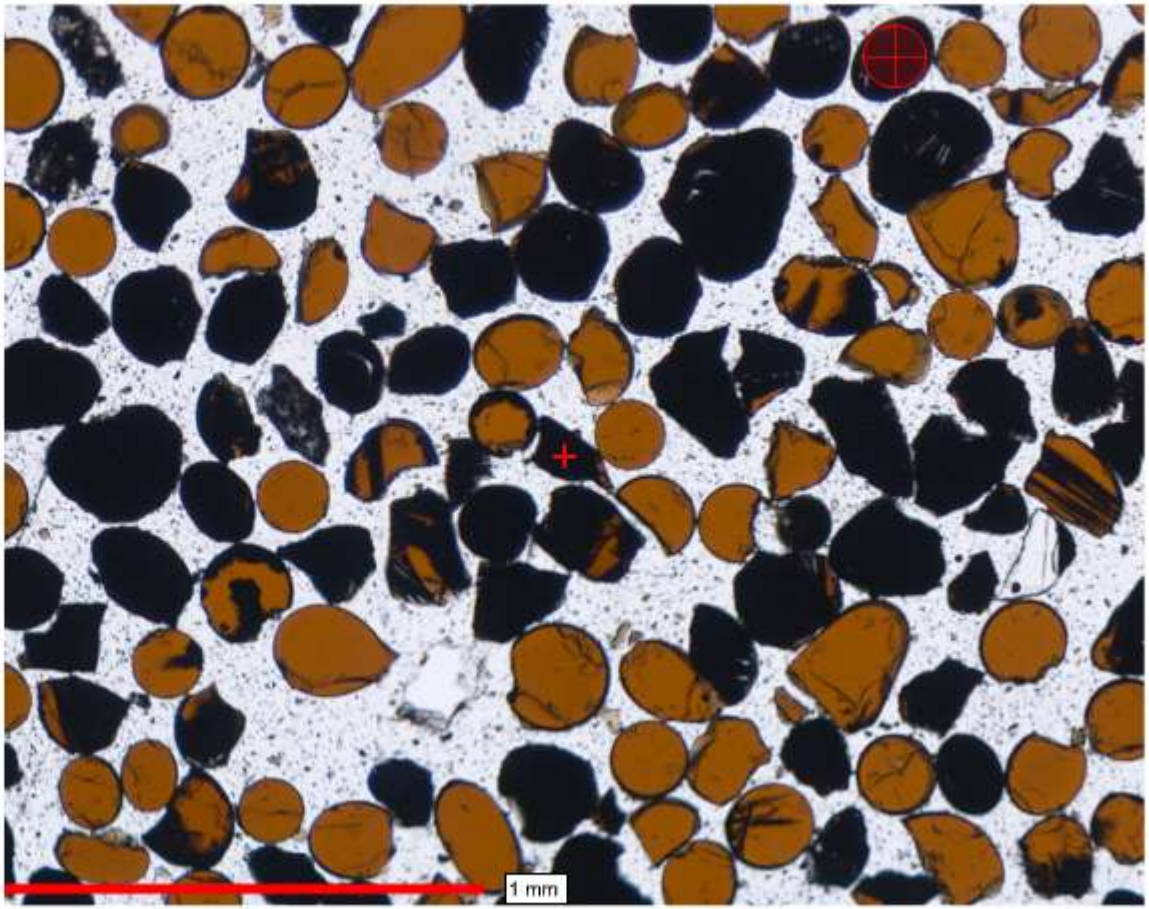

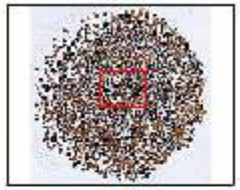

Magnification

- Full specimen
- Low
- Medium
- High

Light

- plane-polarised
- crossed polars

Measurement

- grid
- 10 mm graticule

rotate grid/ graticule

0 °

overlay colour

Cross hairs at: X= 2324, Y= 2101

low high

X Y Go

Description

A Lunar soil samples containing predominantly orange and black spheres, with some mineral and rock fragments.
Location: Taurus-Littrow Region.
Mission: Apollo 17.
Age: 3480 million years.
Petrogenesis: The orange and black spheres in this soil have the same composition (the black spheres are partially crystallized), and are thought to be volcanic in origin.

12022 lunar basalt

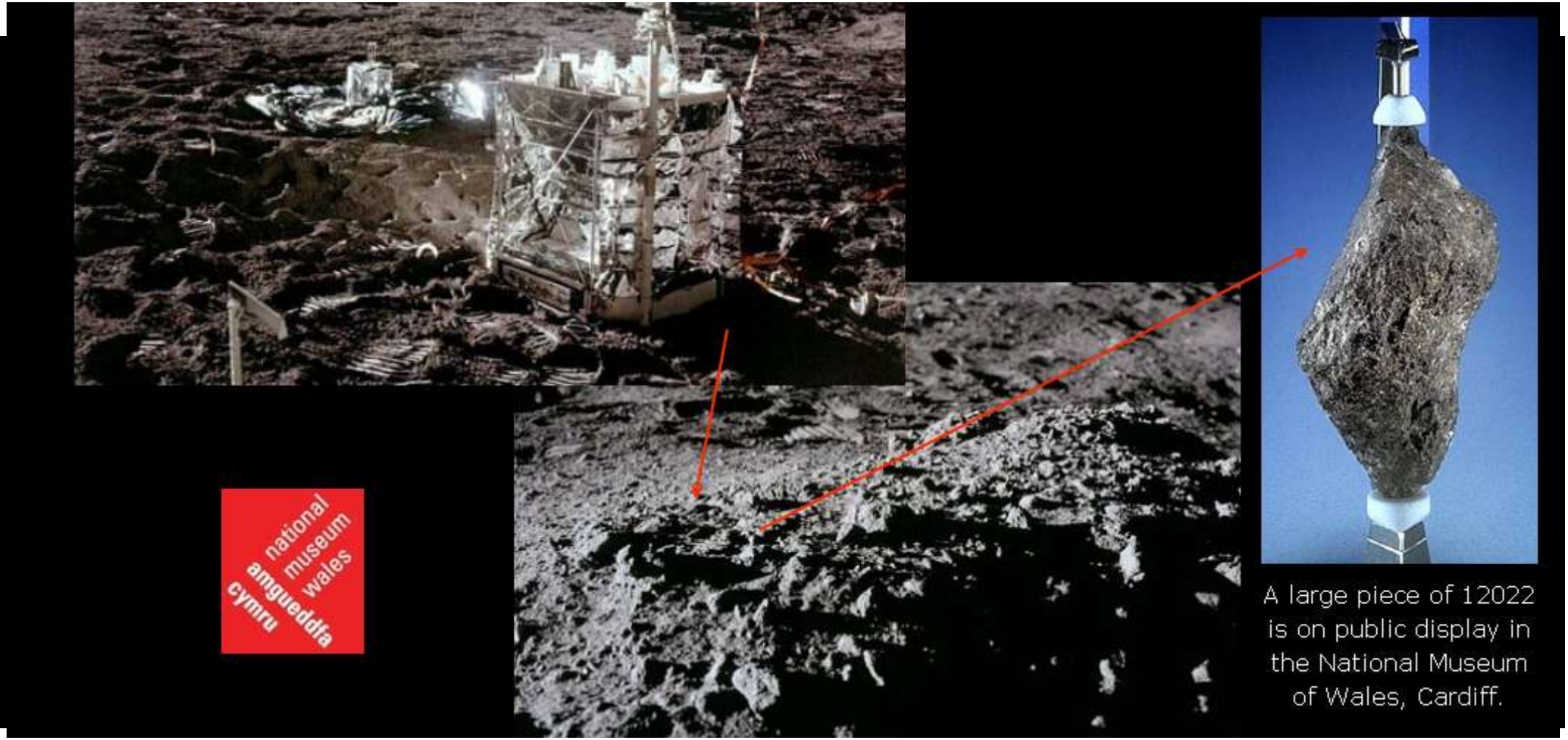

A large piece of 12022 is on public display in the National Museum of Wales, Cardiff.

12022

select a rock specimen...

12022 Ilmenite Basalt

12022 Ilmenite Basalt

Field of view = 2.6 x 2 mm

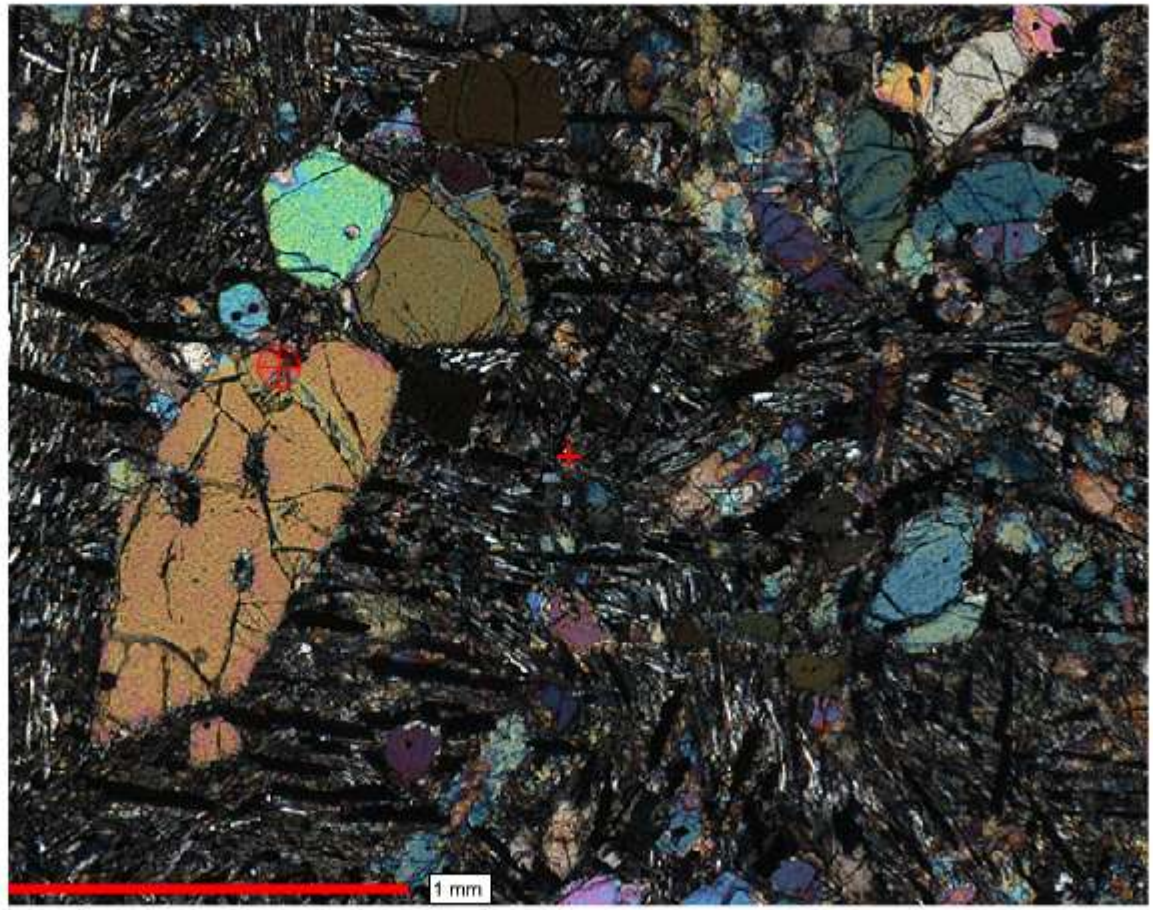

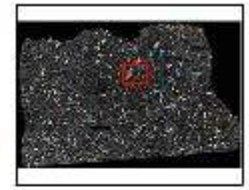

Cross hairs at: X= 6984, Y= 3084

X Y Go

low high

Magnification

- Full specimen
- Low
- Medium
- High

Light

- plane-polarised
- crossed polars

Measurement

- grid
- 10 mm graticule

rotate grid/ graticule

0 °

overlay colour

Description

A medium-grained porphyritic mare basalt containing phenocrysts of olivine and pyroxene (augite and pigeonite). The groundmass consists of feathery intergrowths of plagioclase feldspar, ilmenite, pyroxene and a small amount of glass. Ilmenite has an interesting cross-cutting, parallel, skeletal habit. Accessory minerals include chromite, ulvo-spinel and iron-nickel metal.

Location: Oceanus Procellarum

Mission: Apollo 12

Mobile and other virtual microscopes

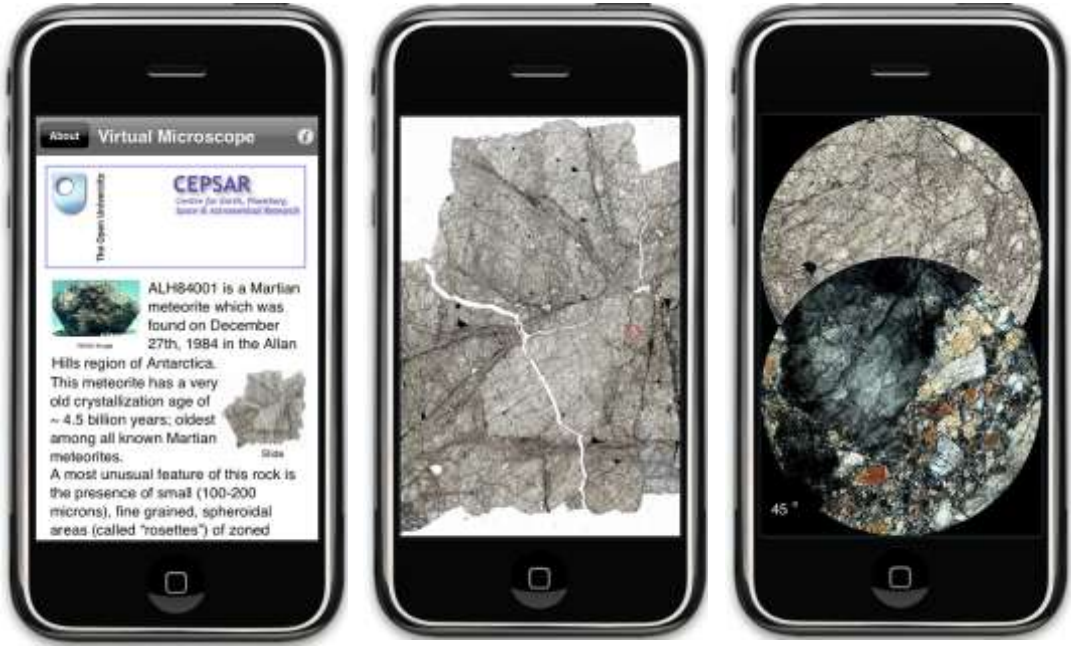

Future

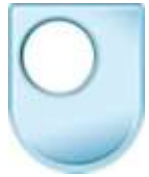

- Teaching collections
- Rocks of the British Isles – with BGS, just need the funding…